Construa a escala maior cuja:

a)

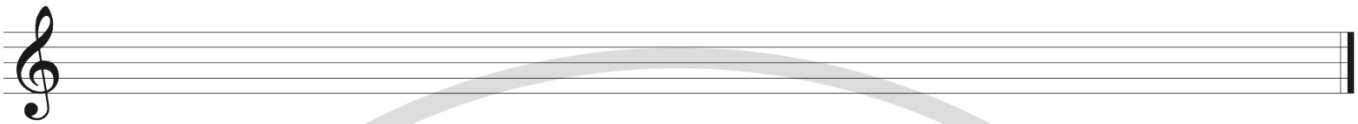

A tônica seja o RE:

b)

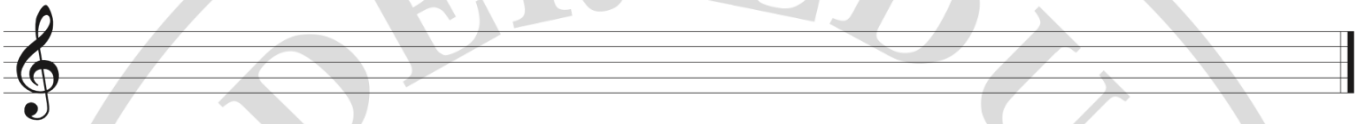

A supertônica seja o LA:

c)

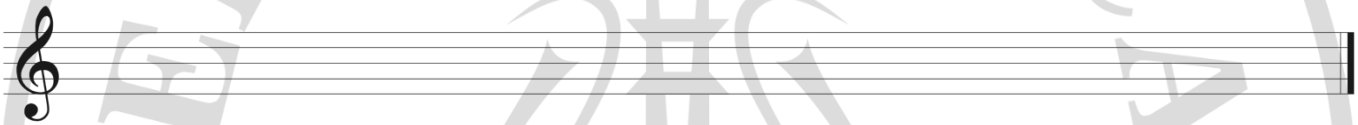

A sensível seja o LA#:

d)

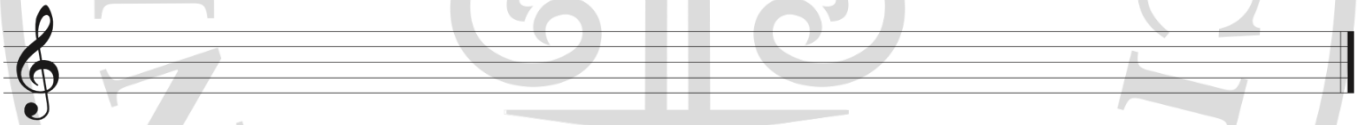

A dominante seja o SOL:

e)

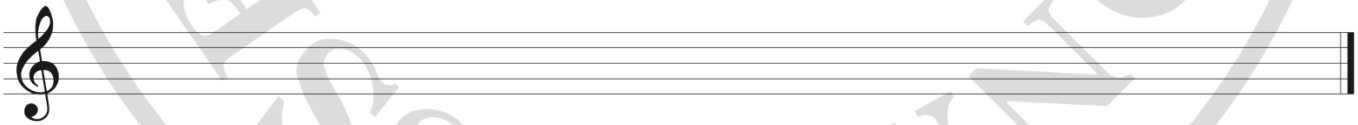

A superdominante seja o SIb:

f)

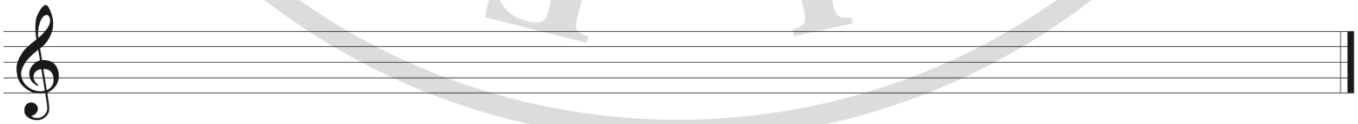

A mediante seja o MIb:

g)

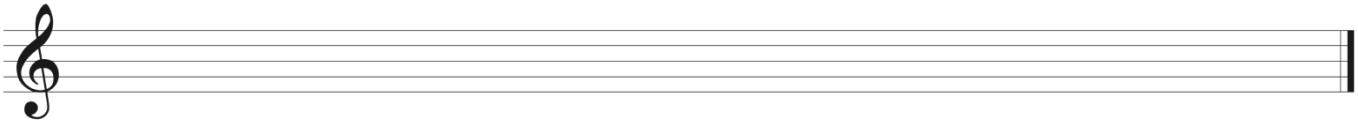

A subdominante seja o FA:

ESSENFELDER EDUCACIONAL